







Solids, Liquids, Gasses

Write in each box whether the indicated picture represents a solid, liquid, or gas.





Solids, Liquids, Gasses

Write in each box whether the indicated picture represents a solid, liquid, or gas.

