Understanding Multiplication

A. For each repeated addition, fill in the boxes.

Repeated Addition	Groups	Factors	Product
2 + 2 + 2	** ** **	2 x 3	6
4 + 4	**** ****	4 x 2	8
3 + 3 + 3	*** *** ***	3 x 3	9
5 + 5	***** *****	5 x 2	10
4 + 4 + 4	**** **** ****	4 x 3	12

B. For each multiplication, fill in the boxes.

Factors	Array	Commutative Property	Product
2 x 3	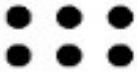	3 x 2	6
4 x 2	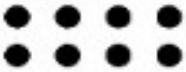	2 x 4	8
5 x 2	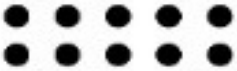	2 x 5	10
5 x 3	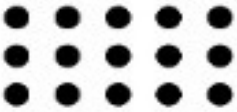	3 x 5	15