DAY 60

Name _____

Addition Practice

A. Solve the addition problems.

1. 3 + 5 = ____
2. 1 + 2 = ____
3. 2 + 3 = ____
4. 4 + 5 = ____
5.

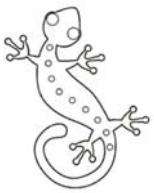

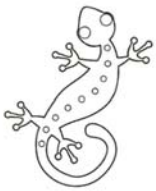

2 + 5 = ____

6. 4 + 2 = ____
7. 5 + 0 = ____
8. 3 + 1 = ____
9. 4 + 4 = ____
10. 2 + 2 = ____

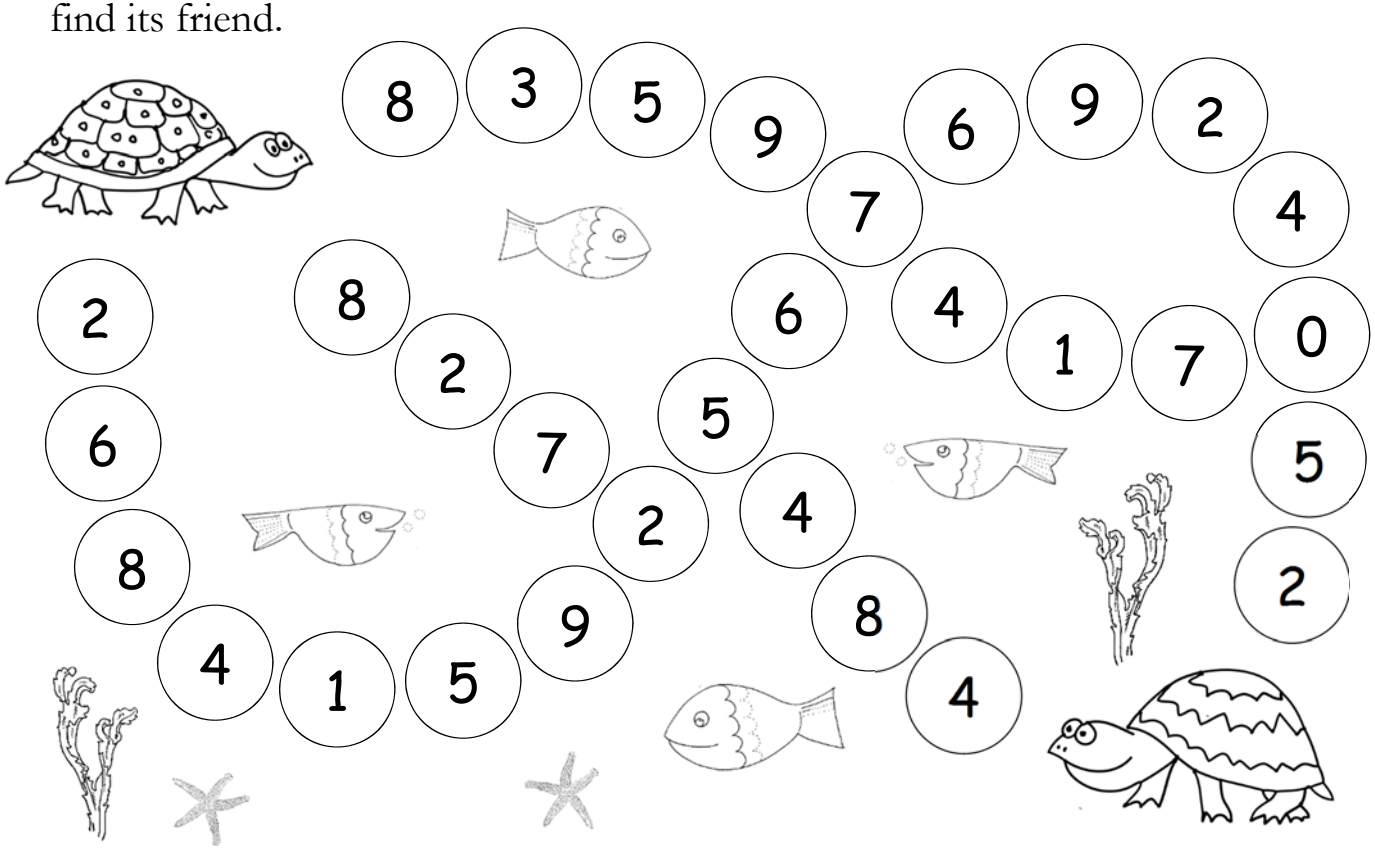

B. Follow the numbers in the order of your answers above to help the turtle find its friend.